Comparer des quantités

Autant que

1-

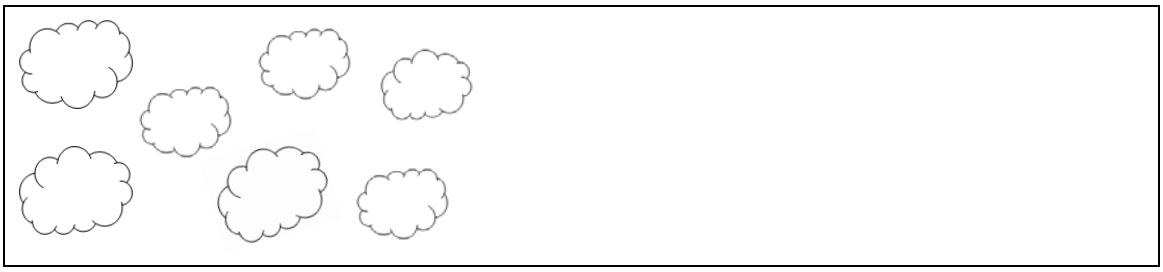

Dessine **autant de** soleils que de nuages

2-

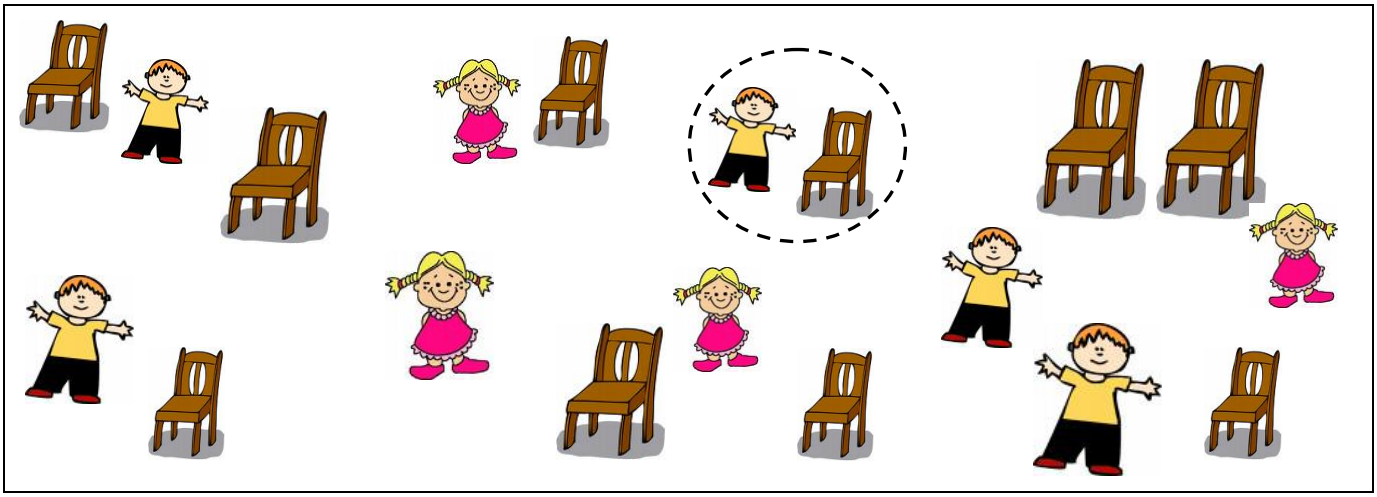

Y'a-t-il **autant de** chaises que d'enfants ? Entoure OUI ou NON

3-

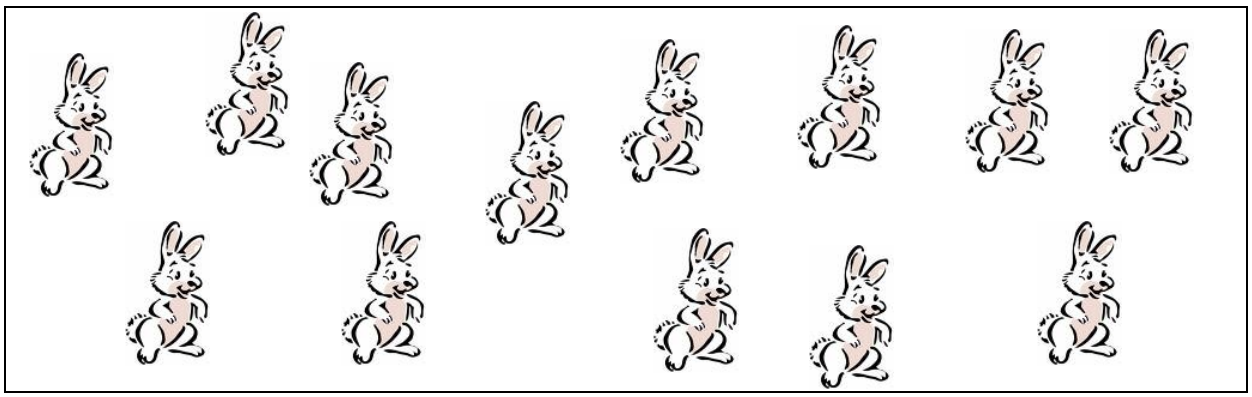

Dessine **autant de** carottes que de lapins

4-

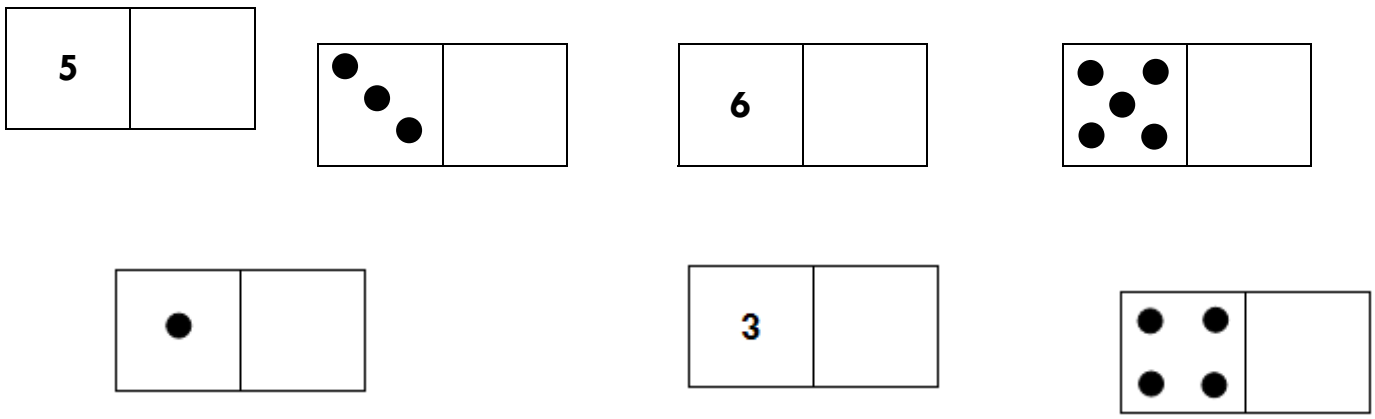

Dessine **autant de** points indiqués dans chaque domino

Comparer des quantités

Autant que

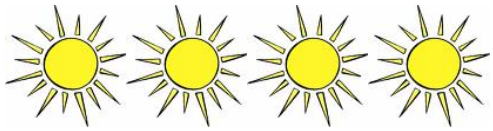

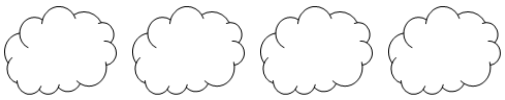

Nombre de nuages 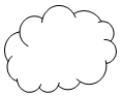 : _____

Nombre de soleils 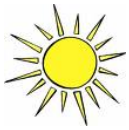 : _____

Il y a **autant** de nuages 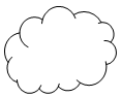 **que** de soleils 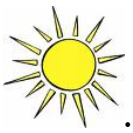 .

Comparer des quantités

Autant que

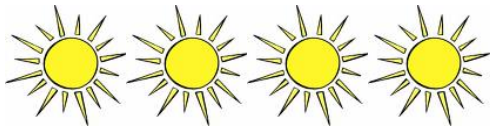

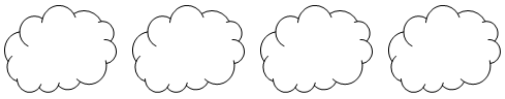

Nombre de nuages 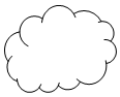 : _____

Nombre de soleils 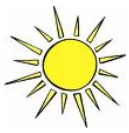 : _____

Il y a **autant** de nuages 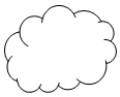 **que** de soleils 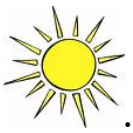 .